Reconnaître les solides

1/ Relie les objets au solide qui leur ressemble :

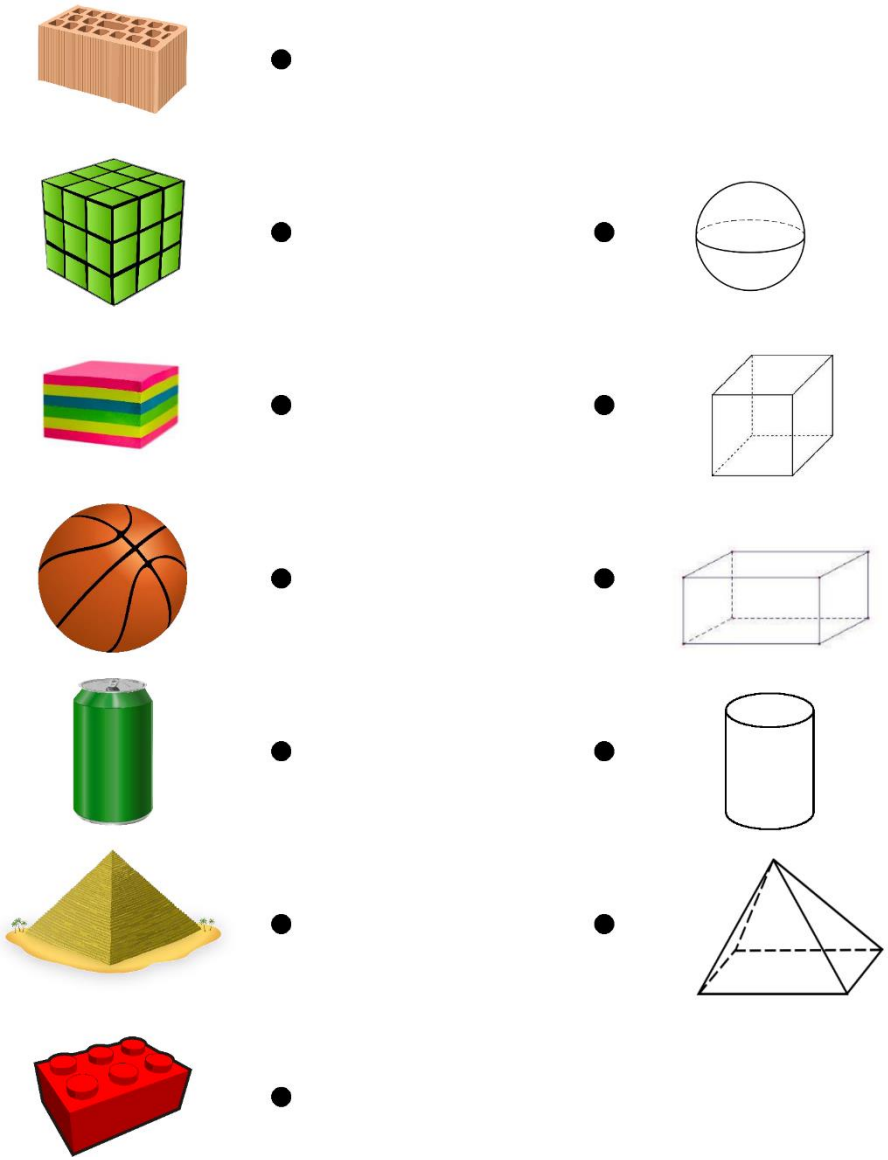

2 / Relie les objets à une de leurs empreintes

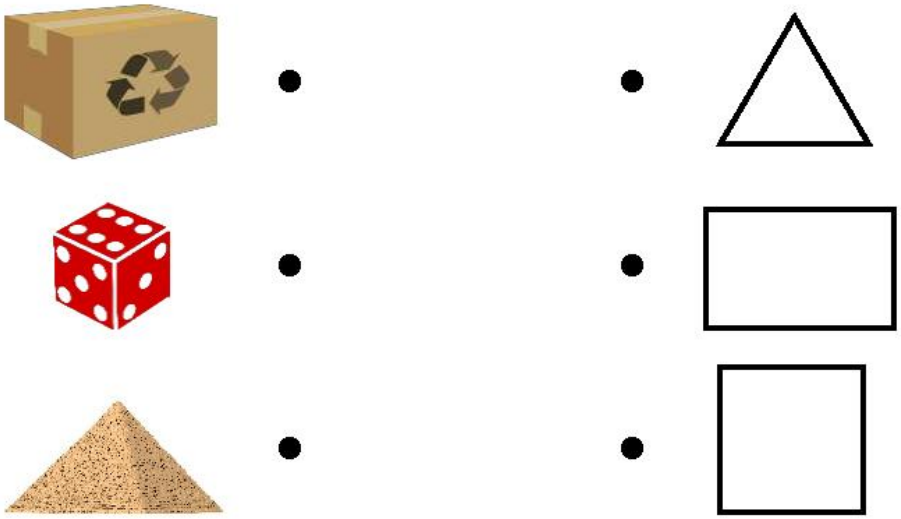

3/ Complète :

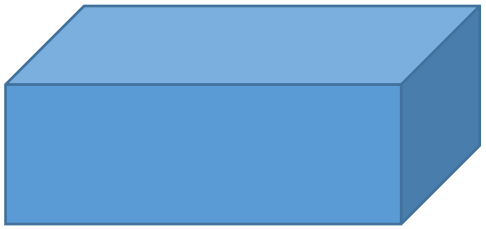

Nombres de faces : _____

Nombre de sommets :_____

Nombre d'arêtes:_____